Ma

KEY STAGE 3

TIER 5–7

Year 9 mathematics test

Paper 2

Calculator allowed

First name _____

Last name _____

Class _____

Date _____

Please read this page, but do not open your booklet until your teacher tells you to start. Write your name, the name of your class and the date in the spaces above.

Remember:

- The test is 1 hour long.
- You **may** use a calculator for any question in this test.
- You will need: pen, pencil, rubber, ruler and a scientific or graphic calculator.
- Some formulae you might need are on page 2.
- This test starts with easier questions.
- Try to answer all the questions.
- Write all your answers and working on the test paper – do not use any rough paper. Marks may be awarded for working.
- Check your work carefully.
- Ask your teacher if you are not sure what to do.

For marking use only

Total marks	

Instructions

Answers

This means write down your answer or show your working and write down your answer.

Calculators

You **may** use a calculator to answer any question in this test.

Formulae

You might need to use these formulae

Trapezium

Area = $\frac{1}{2}(a + b)h$

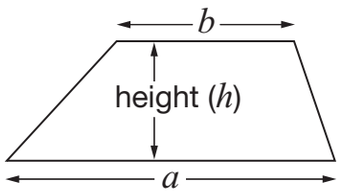

Prism

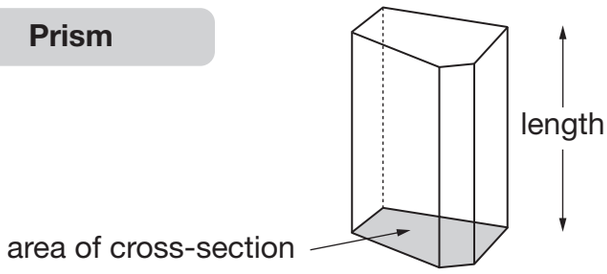

Volume = area of cross-section × length

122009_p2.57.indd 2 07/12/2009 12:43:29

1.

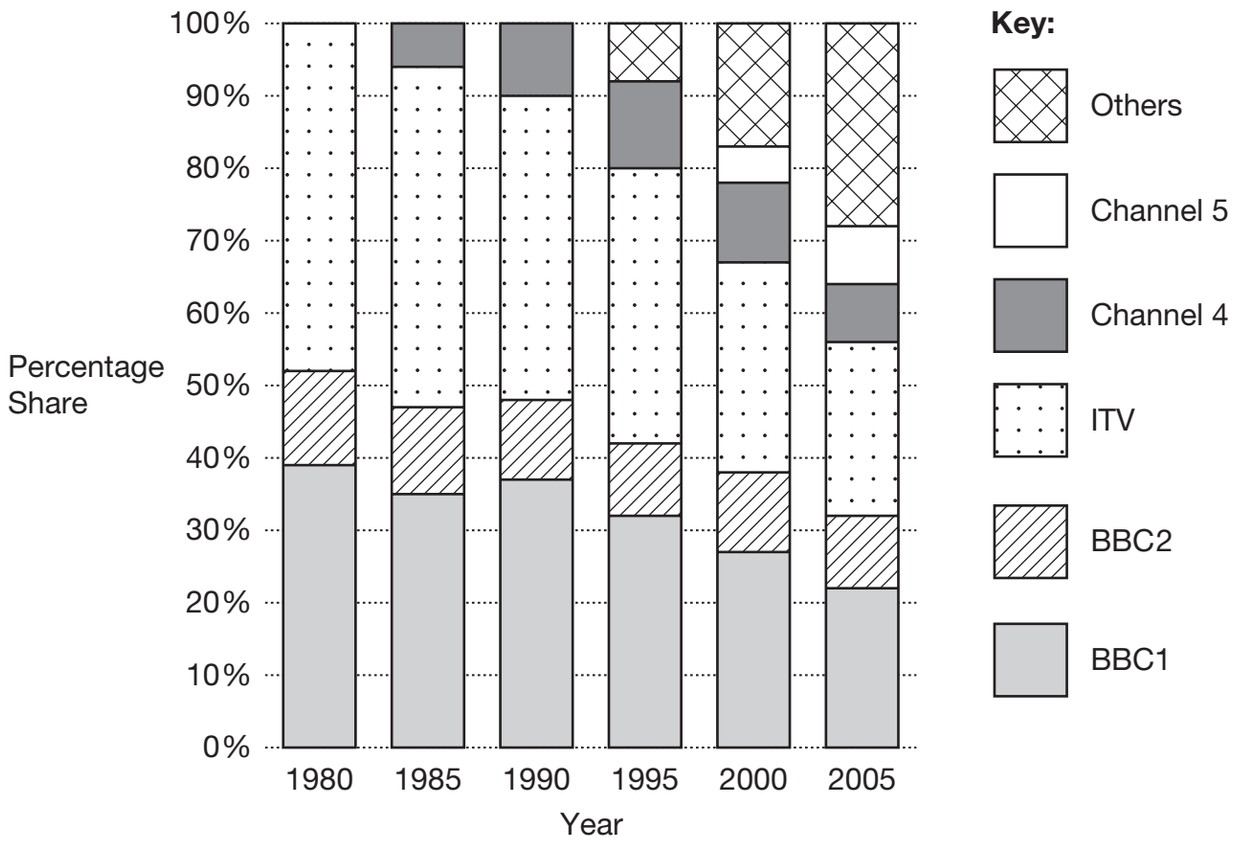

The chart shows the popularity of different television channels.

Complete the missing information.

In **1980**, only three television channels were available. The most popular was _____ . _____ 1 mark

In **2005**, the biggest percentage share is for _____ . _____ 1 mark

The percentage share for _____ remained **almost the same** at about _____% each year. _____ 1 mark

122009_p2.57.indd 3 14/01/2010 16:56:32

2.

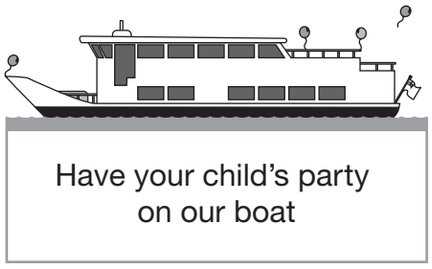

A boat can be hired for children's parties.

The formula below shows the cost.

Cost = £13.50 × the number of children + £23

(a) What is the cost of a party for **8 children**?

£

1 mark

(b) A different children's party cost **£225.50**

How many children were at the party?

2 marks

122009_p2.57.indd 4 07/12/2009 12:43:30

3.

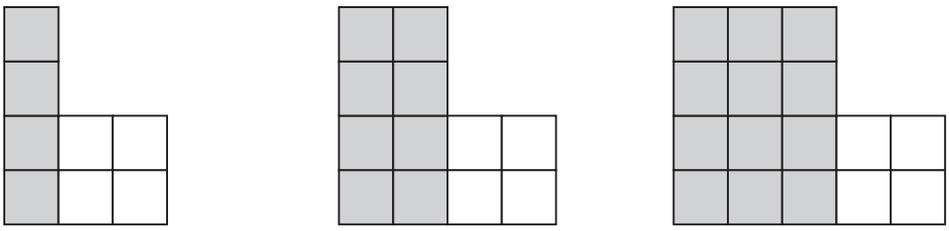

I make a sequence of shapes using grey and white tiles.

shape number 1 | shape number 2 | shape number 3

The total number of tiles in shape number n is $\mathbf{4n + 4}$

(a)

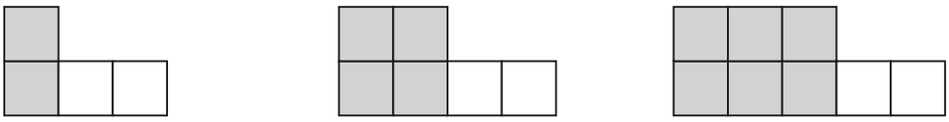

I remove **half the tiles** to make the sequence of shapes below.

shape number 1 | shape number 2 | shape number 3

Complete the sentence.

The total number of tiles in shape number n is _____

1 mark

(b)

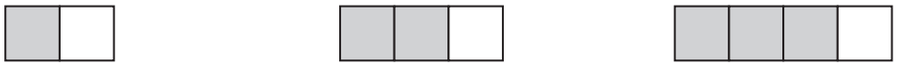

Then I remove **half the tiles** again.

shape number 1 | shape number 2 | shape number 3

Complete the sentence.

The total number of tiles in shape number n is _____

1 mark

122009_p2.57.indd 5 07/12/2009 12:43:31

4. The table shows information about six types of bird that can be seen in Britain.

The birds are listed in order of size from biggest to smallest.

Name of bird	Size of bird	When it can be seen		Average egg length
		Summer	Winter	
Mistle Thrush	↑ Biggest	✓	✓	31 mm
Fieldfare			✓	29 mm
Blackbird		✓	✓	29 mm
Ring Ouzel		✓		30 mm
Song Thrush		✓	✓	27 mm
Redwing	↓ Smallest		✓	26 mm

Use the table to answer these questions.

(a) What is the name of the **smallest** bird that can be seen in **summer**?

_____

1 mark

122009_p2.57.indd 6 07/12/2009 12:43:32

(b)

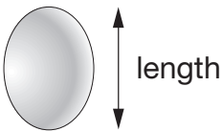

Fred says:

> In this table, the **bigger birds always have bigger egg lengths** than the smaller birds.

Is he correct?

☐ Yes ☐ No

Explain your answer.

1 mark

122009_p2.57.indd 7 07/12/2009 12:43:32

5. People pay to visit a garden.

Tickets:	
Age 16 and over	£3.60
Under 16	£2.25

145 people pay.

39 of them are **under 16**

How much ticket money is paid altogether?

£

2 marks

122009_p2.57.indd 8 07/12/2009 12:43:32

6.

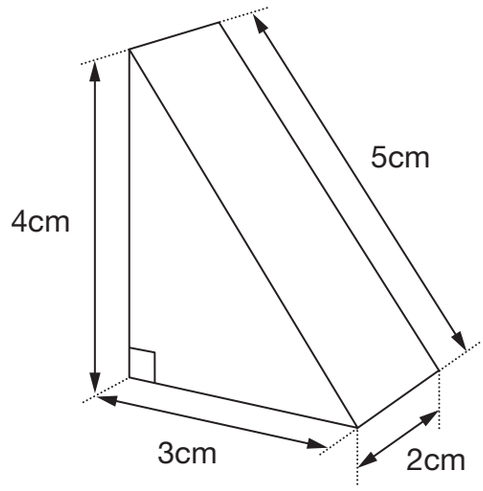

The diagram shows a prism.

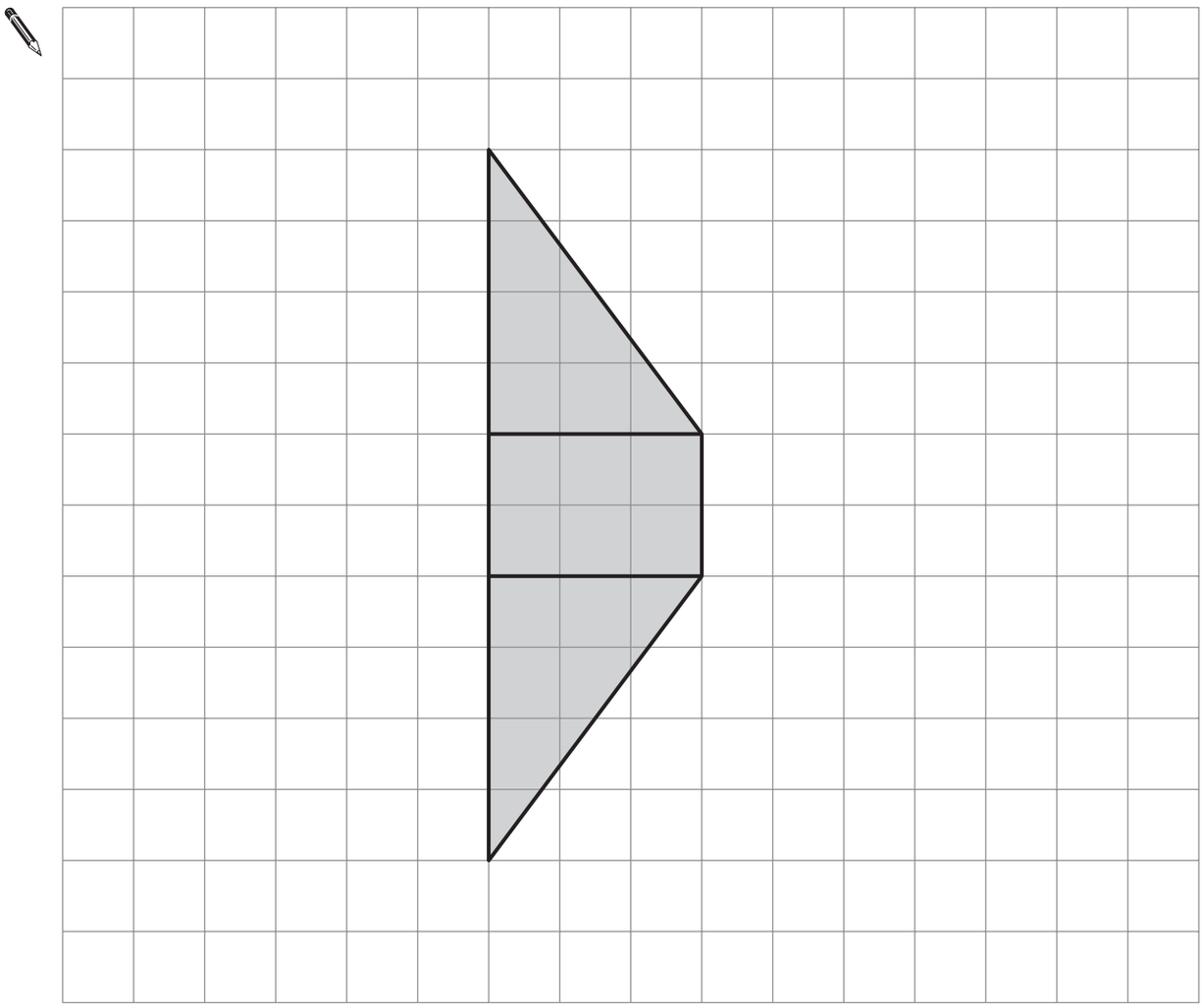

The centimetre square grid below shows part of the net for the prism.

Complete the **net accurately**.

1 mark

1 mark

122009_p2.57.indd 9 07/12/2009 12:43:32

7. (a) Dave says:

30 is the **only** multiple of 3 that ends in a zero.

Is he correct?

☐ Yes ☐ No

Explain your answer.

1 mark

(b) Ali says:

30 is the **only** number that is divisible by both 5 and 2

Is she correct?

☐ Yes ☐ No

Explain your answer.

1 mark

122009_p2.57.indd 10 07/12/2009 12:43:33

8.

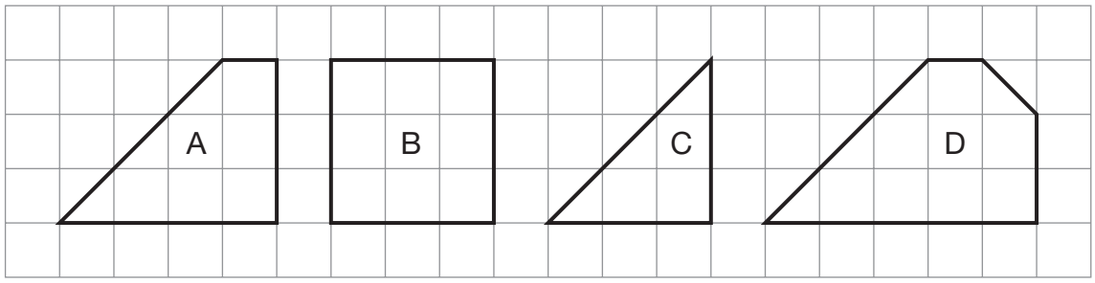

Each shape on this square grid has angles that are 45°, 90° or 135°

Complete the table.

	A	B	C	D
Number of 45° angles	1			
Number of 90° angles	2			
Number of 135° angles	1			

2 marks

9. (a) Write a number that is **bigger than $5\frac{2}{3}$** but **smaller than 6**

1 mark

(b) Now write a number that is **bigger than 5.6** but **smaller than $5\frac{2}{3}$**

1 mark

122009_p2.57.indd 11 07/12/2009 12:43:33

10.

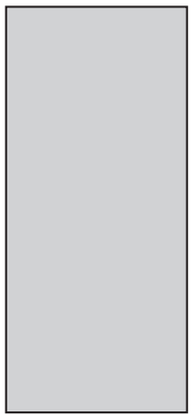

The shaded rectangle is **twice as long** as it is wide.

The **perimeter** of the rectangle is **30 cm**.

Not drawn accurately

What is the **area** of the rectangle?

_____ cm^2

2 marks

122009_p2.57.indd 12 07/12/2009 12:43:34

11.

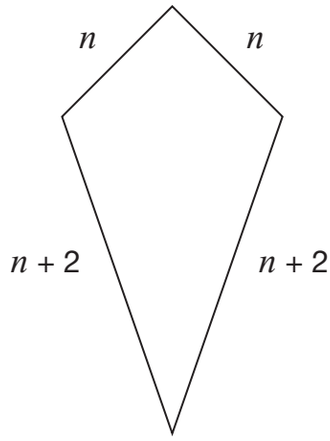

The diagram shows a kite.

The side lengths are in centimetres.

Not drawn accurately

(a) When $\boldsymbol{n} = \mathbf{9}$, what is the perimeter of the kite?

_____ cm

1 mark

(b) When the perimeter of the kite is **100 cm**, what is the value of n?

$n =$ _____

2 marks

122009_p2.57.indd 13 07/12/2009 12:43:34

12. I have a fair six-sided dice, numbered **4**, **9**, **12**, **16**, **20** and **24**

I am going to roll the dice.

(a) What is the probability of rolling a **multiple of 4**?

1 mark

(b) What is the probability of rolling a **square number**?

1 mark

122009_p2.57.indd 14 07/12/2009 12:43:34

13. The price of a coat is £65

In a sale the price is **reduced** by **15%**

What is the sale price of the coat?

£

2 marks

14.

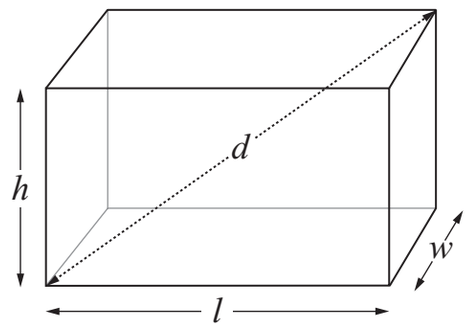

A cuboid has length, l, width, w, and height, h

The distance between opposite corners is d

Look at the formula.

$$d^2 = l^2 + w^2 + h^2$$

Use the formula to find the value of d when $l = 6$, $w = 2$ and $h = 3$

$d =$ _____

2 marks

122009_p2.57.indd 15 07/12/2009 12:43:34

15. (a) Is it possible to draw a triangle with **angles** 150°, 10° and 10°?

☐ Yes ☐ No

Explain your answer.

1 mark

(b) Is it possible to draw a triangle with **sides** 150 cm, 10 cm and 10 cm?

☐ Yes ☐ No

Explain your answer.

1 mark

122009_p2.57.indd 16 07/12/2009 12:43:34

16.

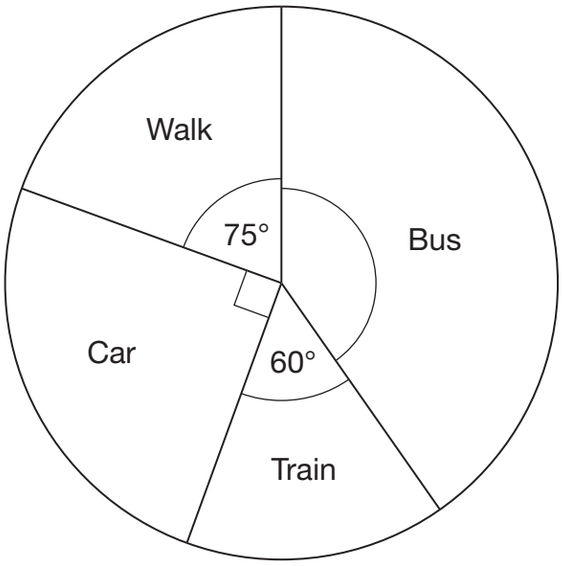

The pie chart shows how pupils in class 9A travelled to school one morning.

Not drawn accurately

5 pupils in class 9A **walked** to school.

Work out how many pupils in class 9A travelled by **bus**.

_____ pupils

2 marks

122009_p2.57.indd 17 07/12/2009 12:43:35

17. (a) Every day a machine makes **500 000** drawing pins and puts them into boxes.

The machine needs **150** drawing pins to fill a box.

How many boxes can be filled with the 500 000 drawing pins?

_____ boxes

1 mark

(b) Each drawing pin is made from **0.23g** of metal.

How many drawing pins can be made from **1kg** of metal?

_____ drawing pins

2 marks

122009_p2.57.indd 18 07/12/2009 12:43:35

18. Here are some exchange rates.

£1	=	2.03	American dollars
£1	=	2.15	Canadian dollars

Use the exchange rates to answer these questions.

(a) How many **more Canadian** dollars than American dollars would you get for £250?

dollars

2 marks

(b) How many **more pounds (£)** would you get for 250 American dollars than for 250 Canadian dollars?

£

2 marks

122009_p2.57.indd 19 07/12/2009 12:43:35

19. The first square number is 1, and the sum of the **first 20** square numbers is **2870**

Work out the sum of the **first 21** square numbers.

2 marks

20. There are five people in the Smith family.

Females	Males
Mrs Smith, 38 years old	Mr Smith, x years old
Tina Smith, 9 years old	Ben Smith, y years old
Helen Smith, 7 years old	

The **mean** age of the **males** is **28**

What is the **mean** age of all **five** people in the family?

2 marks

122009_p2.57.indd 20 07/12/2009 12:43:35

21.

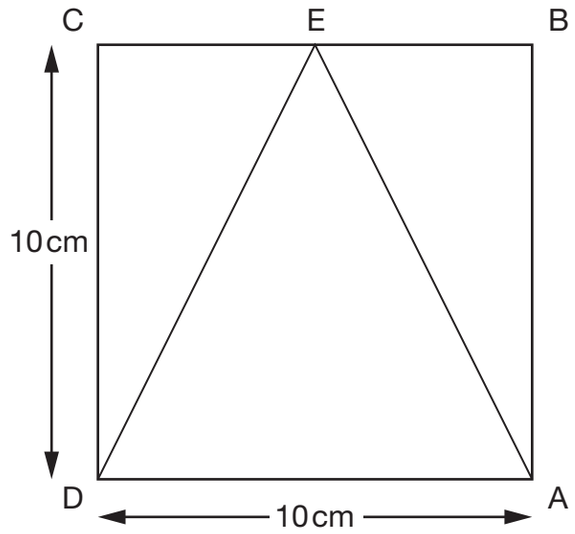

The **square** ABCD has side length 10cm.

E is the midpoint of BC.

Not drawn accurately

Work out the length of DE.

Give your answer correct to **one decimal place**.

_____ cm

3 marks

122009_p2.57.indd 21 07/12/2009 12:43:35

22.

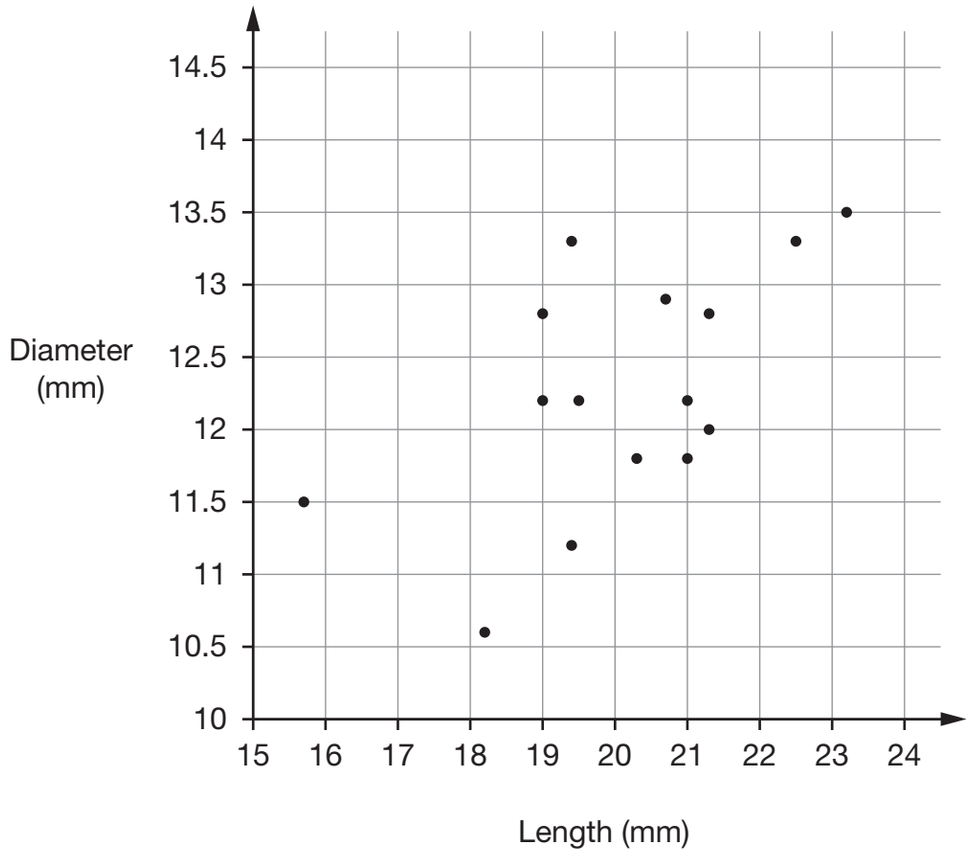

The scatter graph shows the lengths and diameters of 15 acorns.

(a) What is the **modal class** of the **lengths** of the acorns?

Tick (✓) your answer.

☐ 18 mm ≤ length < 19 mm ☐ 19 mm ≤ length < 20 mm

☐ 20 mm ≤ length < 21 mm ☐ 21 mm ≤ length < 22 mm

1 mark

(b) Which point on the graph shows the **median length** of the acorns?

Put a ring round it.

1 mark

122009_p2.57.indd 22 07/12/2009 12:43:36

(c) Which scatter graph shows the **line of best fit**?

Tick (✓) the correct diagram.

☐ Diagram **A**

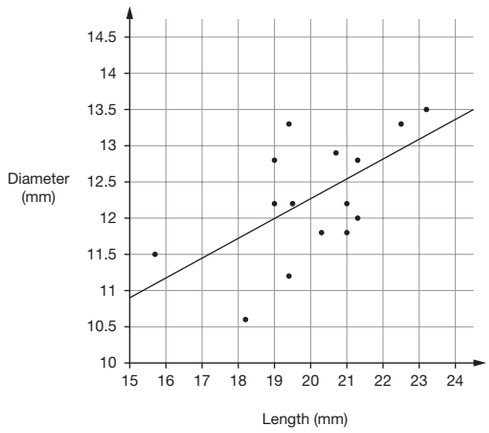

☐ Diagram **B**

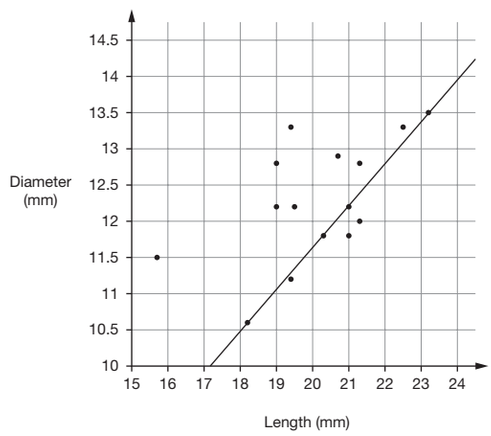

☐ Diagram **C**

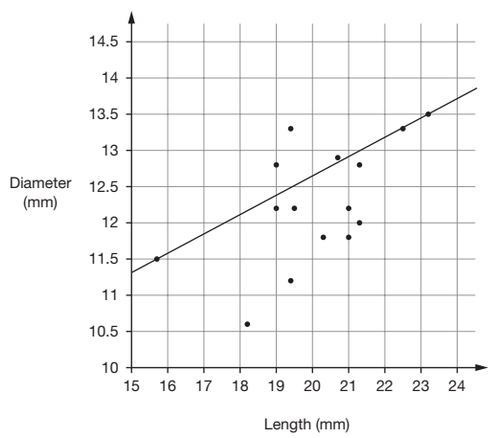

1 mark

122009_p2.57.indd 23 07/12/2009 12:43:36

23.

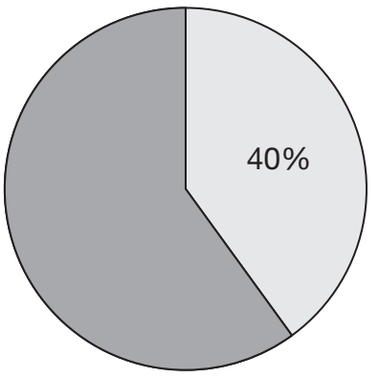

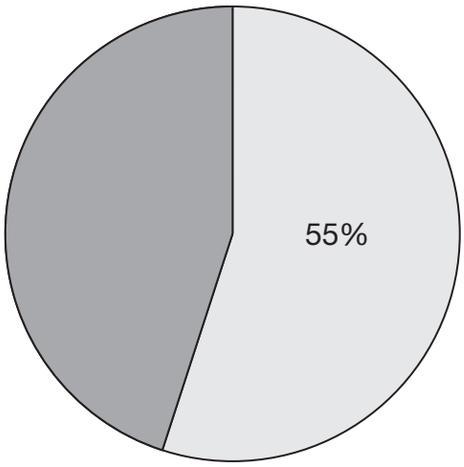

Look at the pie charts showing information about the world population in the years 1950 and 2000.

1950

World population 4000 million

2000

World population 6300 million

Key:

People living in towns and cities

People living elsewhere

In the year 2000, **more** people lived in towns and cities than in 1950.

How many more?

_____ million

2 marks

122009_p2.57.indd 24 07/12/2009 12:43:36

24. This question is about number sequences and what their nth terms could be.

Write the missing information in each table.

First four terms of the sequence				nth term
3	6	9	12	$3n$
4	7	10	13	_____
_____	_____	_____	_____	$3(n + 1)$

_____ 1 mark

_____ 1 mark

First four terms of the sequence				nth term
1	4	9	16	n^2
0	3	8	15	_____
9	16	25	36	$(n +$ _____$)^2$

_____ 1 mark

_____ 1 mark

122009_p2.57.indd 25 07/12/2009 12:43:36

25. (a) Show that, at **40km/h**, it takes 1 minute 30 seconds to travel 1km.

1 mark

(b) At **80km/h**, how many seconds does it take to travel 1km?

_____ seconds

1 mark

122009_p2.57.indd 26 07/12/2009 12:43:37

END OF TEST

122009_p2.57.indd 27 07/12/2009 12:43:37

© Qualifications and Curriculum Authority 2010

QCDA/10/4340 (Pupil pack)
QCDA/10/4333 (Teacher pack)
122009

122009_p2.57.indd 28 07/12/2009 12:43:37